COUNT AND MATCH

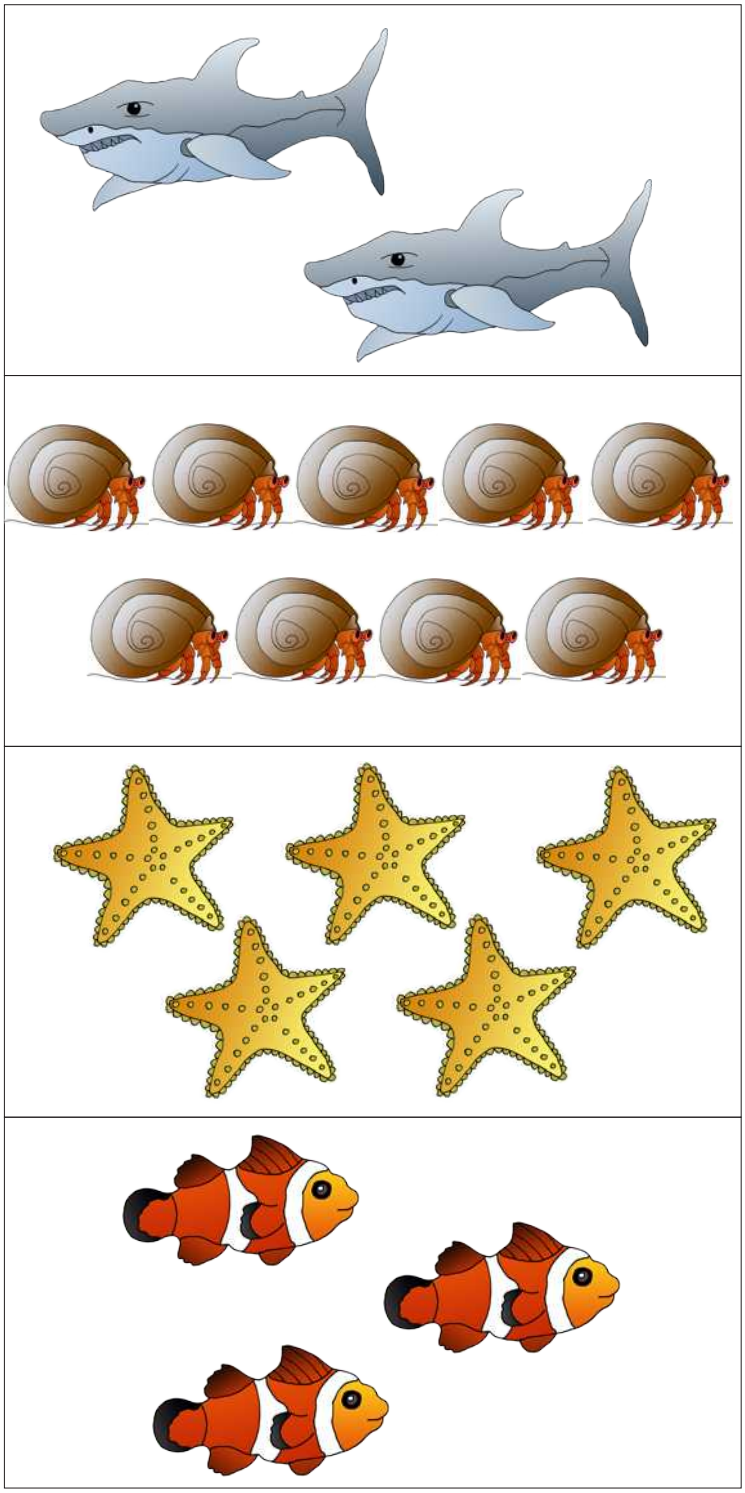

Count the number of creatures in the boxes on the left. Draw a line to the number on the right that tells how many are in the box. Be careful. There are extra numbers to trick you!

1
2
3
4
5
6
7
8
9
10

Copyright 2005-2012 by The Adventures of Scuba Jack, Inc., All rights reserved.